HOLY FAITH PRESENTATION SCHOOL

RAWALPORA SRINAGAR KASHMIR
Contact No.: 0194-3565276
Winter Assignment (Class – 2nd)

Subject: Maths **FA-1 & FA-2**

FA-1

Chapter No.1 **Chapter: What is long, what is Round?**

To be done on single line Notebook...

Q1:-.

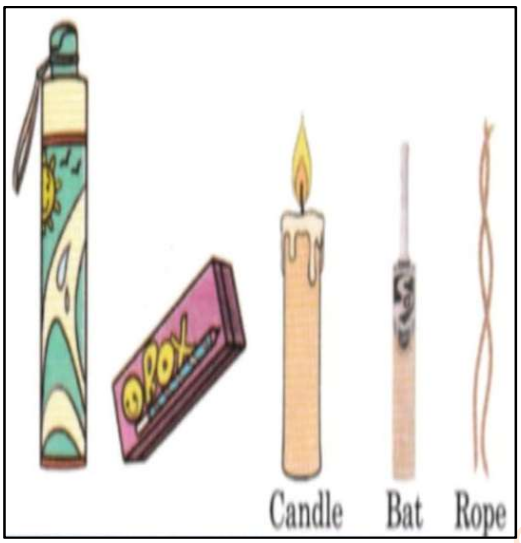

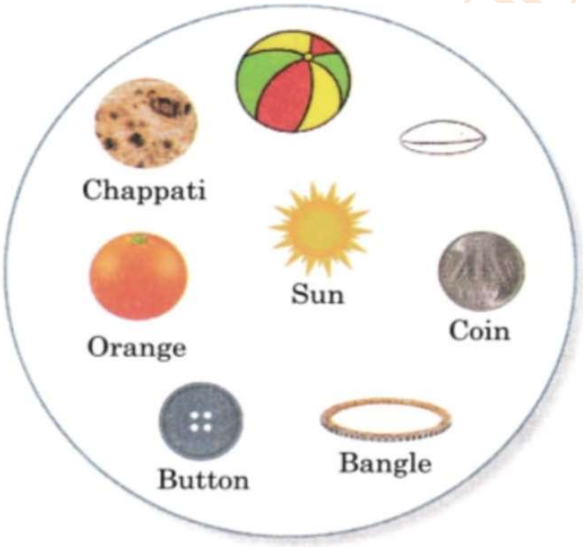

Draw round objects in circle (○) and long objects in square (□).

Q2:- Name and draw the things which roll..

Sol :- 1. Ball 2. Tyre 3. Apple 4. Orange 5. Football

Draw these pictures yourself.

Q3 :-Name and draw the things which slide.

Sol:- 1.Duster 2.Notebook 3.Laptop 4.Tray 5.Matchbox

Draw these pictures yourself.

Q4:- Name and draw the things which both roll and slide.

Sol:- 1.Coins 2.Wheel 3.Pencil 4.Bowl 5.Bottle

Draw these pictures yourself.

HOLY FAITH PRESENTATION SCHOOL

HOLY FAITH PRESENTATION SCHOOL

RAWALPORA SRINAGAR KASHMIR
Contact No.: 0194-3565276
Winter Assignment (Class – 2nd)

Q5:-

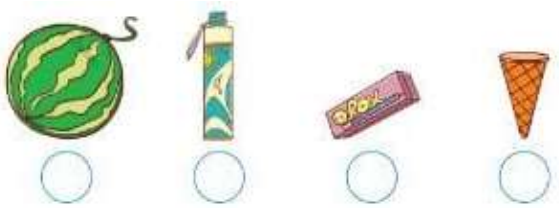

Tick the shape which is similar to a ball.

Q6:-

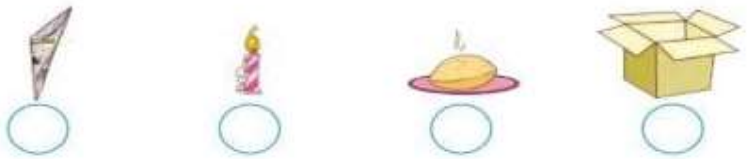

Tick the shape which is similar to a cap.

Q7:-Name and draw the things which makes tower.

Sol:- 1.Matchboxes 2.Cups 3.Erasers 4.Blocks 5.Glasses

Q8:-Name and draw the things that spin.

Sol:- 1.Coin 2. Spinning top 3. Wheel 4. Bottle 5.CD

Q9:-Find whether the following objects roll, slide or do both. Put ☑ or ☒.

Object	Rolls	Slides	Rolls as well as slides
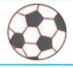			
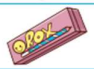			
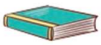			
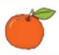			
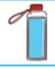			
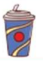			
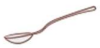			
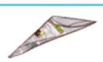			

Q10:- Do the activity of Page No.6 yourself.

HOLY FAITH PRESENTATION SCHOOL

HOLY FAITH PRESENTATION SCHOOL

RAWALPORA SRINAGAR KASHMIR
Contact No.: 0194-3565276
Winter Assignment (Class – 2nd)

Chapter No :-2 **Chapter :- Counting in Groups**

To be done on notebook.

Q1:-

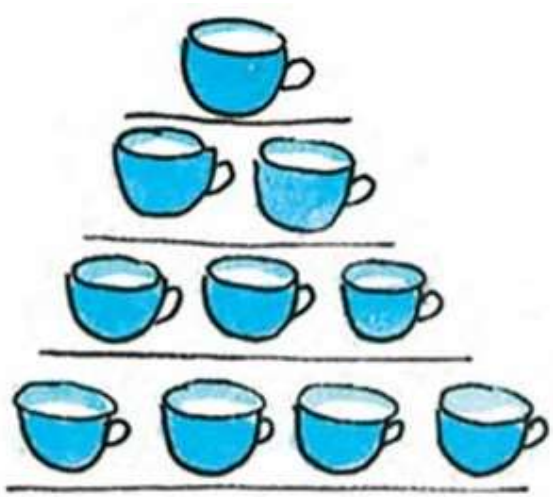

Can you guess how many cups?

1 + 2 + 3 + 4 = 10 cups

There are 10 cups.

Q2:-

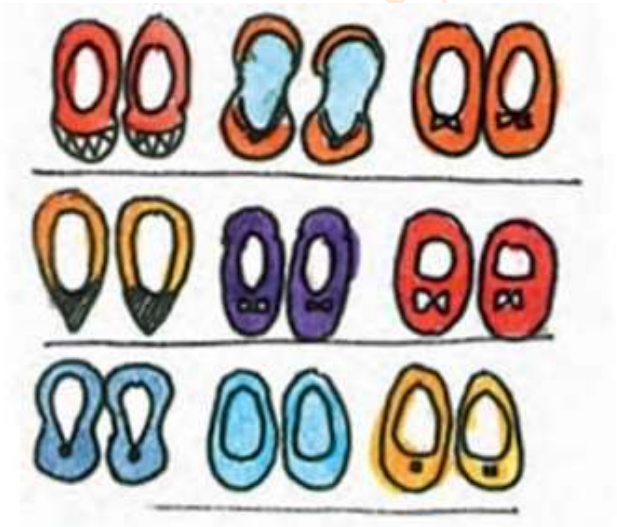

Can you guess how many pairs of shoes?

There are 3 pairs in each line.

3 + 3 + 3 = 9 pairs

There are 9 pairs of shoes.

HOLY FAITH PRESENTATION SCHOOL

HOLY FAITH PRESENTATION SCHOOL

RAWALPORA SRINAGAR KASHMIR
Contact No.: 0194-3565276
Winter Assignment (Class – 2nd)

Do Page No. 10 yourself on book.

Q3:-

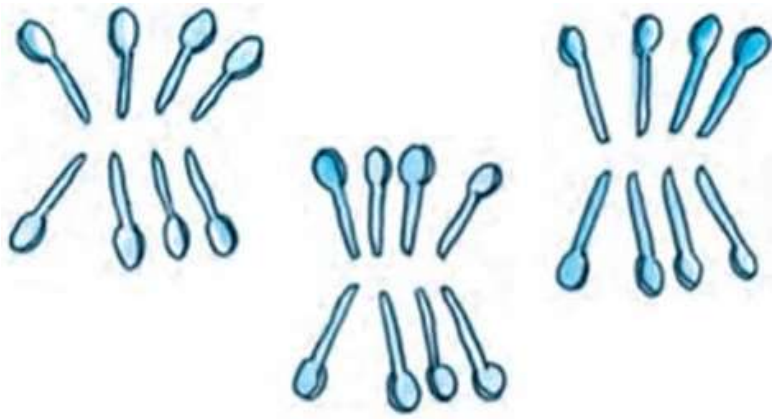

How many groups of spoons.

Sol:- There are three groups of spoons.

(a) How many in each group?

Sol:- There are 8 spoons in each group.

(b) Guess the total number of spoons.

Sol:- There are 24 spoons.

Q4:-Tick the correct answer.

(a) Number of teeth in your mouth.

Sol :- More than 40

Less than 40. (✓)

(b) Number of seeds in an orange.

Sol:- More than 50

Less than 50. (✓)

(c) Number of matchsticks in a matchbox.

Sol:- More than 30 (✓)

Less than 30

HOLY FAITH PRESENTATION SCHOOL

(d) Number of spokes in one cycle wheel.

Sol:- More than 20

Less than 20 (✓)

Q5:-write more or less in the given blanks.

a) 40 is _____than 30.

b) 30 is _____than 40.

c) 48 is _____than 32.

d) 32 is _____than 48.

e) 53 is _____than 45.

f) 45 is _____than 53.

Q6:-write the page numbers in correct order.

a) 10, 11, 12, 13, 14, 15.

b) 5, 6, 7, 8, 9, 10.

c) 43, 44, 45, 46, 47, 48.

d) 78, 79, 80, 81, 82, 83.

Do Page No. 13 on book.

HOLY FAITH PRESENTATION SCHOOL

HOLY FAITH PRESENTATION SCHOOL

RAWALPORA SRINAGAR KASHMIR
Contact No.: 0194-3565276
Winter Assignment (Class – 2nd)

Q7:-

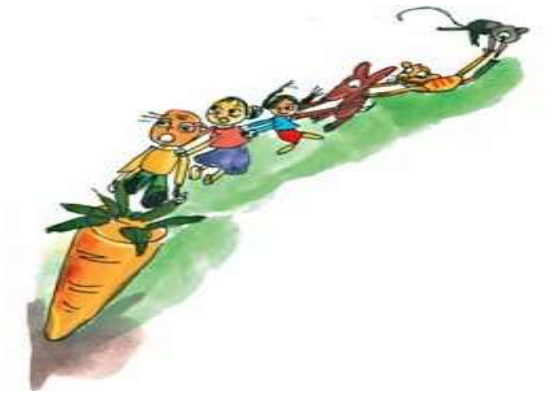

Look at the picture and write the correct answer. (Do it on book Page no. 18)

a) How many are pulling the carrot out?

Sol:- 6

(b) Who was the first one to pull it?

Sol :- Old man

(c) The cat is _____ in the line

Sol:- Fifth

(d) Who was the fourth one to pull the carrot? _____

Sol:-The dog

(e) How many were pulling the carrot before the cat came to help them?

Sol:- 4

Q8:-write and learn the ordinal numbers.

1. First	2. Second	3. Third	4. Fourth	5.Fifth
6. Sixth	7. Seventh	8. Eighth	9. Ninth	10.Tenth

Q9:-Make a design of your own choice with different bindies on your notebook.

Q10:- write and learn table of 2 and 3 on notebook.

HOLY FAITH PRESENTATION SCHOOL

HOLY FAITH PRESENTATION SCHOOL

RAWALPORA SRINAGAR KASHMIR
Contact No.: 0194-3565276

Winter Assignment (Class – 2nd)

FA-2

Chapter No:-3 **Chapter:- How much can you carry?**

To be done on Note book...

Q1:- Name and draw five things which is heavier.

1. Bucket 2. Chair 3. Water melon 4. Log 5. Football

Q2:-Name and draw five things which is lighter.

1. Balloon 2. Leaf 3. Kite 4. Pencil 5. Chalk

Q3:-

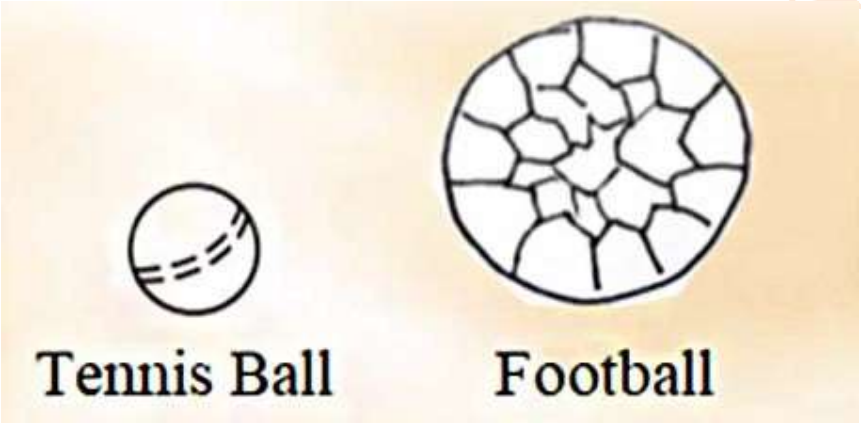

Colour the one which is lighter.

Q4:-Draw a line to match the heavier one.

a)

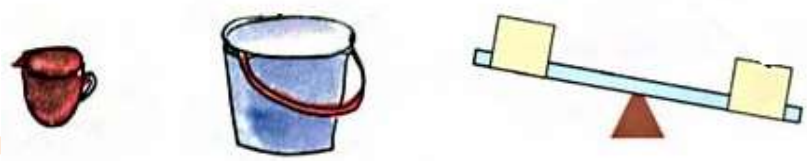

b)

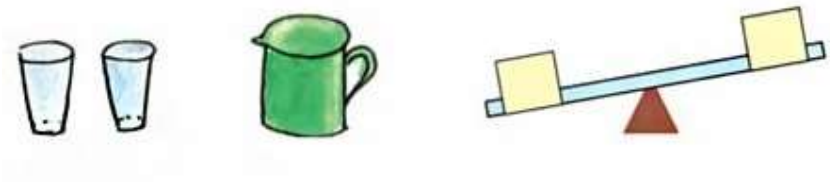

Q5:-Tick the correct option:-

a) A bucket is heavier / lighter than a mug.

b) A pencil is heavier / lighter than a school bag.

c) A football is heavier / lighter than a tennis ball.

d) A chalk is heavier / lighter than a book.

Q6:-Tick the heavy objects and cross out the light ones.

a) Tree	( )	Leaf	( )
b) Mango	( )	Flower	( )
C) Books	( )	Paper	( )
d) Balloon	( )	Bag	( )

Do Page No.27 yourself on book.

Chapter No:- 4 Chapter:- Counting in Tens

To be done on notebook

Addition:- Addition means putting together two or more than two numbers.

2 + 4 = 6

8 + 5 = 13

6 + 5 = 11

15 + 2 = 17

10 + 3 =13

Q1:- Write in Tens and Ones.

a) 12 = 1 ten +2 ones

b) 45 = 4 tens + 5 ones

c) 67 = 6 tens + 7 ones

d) 98 = 9 tens + 8 ones

e) 37 = 3 tens + 7ones

HOLY FAITH PRESENTATION SCHOOL

HOLY FAITH PRESENTATION SCHOOL

RAWALPORA SRINAGAR KASHMIR
Contact No.: 0194-3565276
Winter Assignment (Class – 2nd)

Q2:- Write the standard form:-

a) 2 tens + 6 ones = _____ b) 5 tens + 9 ones = _____

c) 6 tens + 3 ones = _____ d) 9 tens + 2 ones = _____

e) 4 tens + 7 ones = _____

Q3:- Order of Numbers.

1. Arrange in increasing order.

a. 10, 34, 42, 26 ____, _____ ,_____, _____

b. 59, 48, 26, 47 _____ ,_____, _____, _____

c. 15, 22, 46, 18 _____, _____ ,_____ ,_____

d. 43, 12, 45, 34 _____ ,_____, _____ ,_____

2. Arrange in decreasing order.

a. 46, 58, 17, 26 _____ ,_____ ,_____ ,_____

b. 15, 48, 33, 20 _____, _____ _,_____, _____

c. 39, 48, 45, 22 _____ ,_____, _____ ,_____

d. 83, 48, 26, 42 _____ ,_____ ,_____ ,_____

Q4:- Single digit Addition.

2	4	3	9	7
+2	+7	+2	+3	+2
8	1	3	6	5
+2	+3	+2	+3	+2
4	1	6	6	4
+2	+8	+2	+5	+3

HOLY FAITH PRESENTATION SCHOOL

HOLY FAITH PRESENTATION SCHOOL

RAWALPORA SRINAGAR KASHMIR
Contact No.: 0194-3565276
Winter Assignment (Class – 2nd)

Q5:-Two digit Addition.

1) 51 + 42 = ____
2) 37 + 42 = ____
3) 42 + 36 = ____
4) 52 + 34 = ____
5) 33 + 35 = ____
6) 27 + 62 = ____
7) 11 + 34 = ____
8) 67 + 12 = ____
9) 34 + 42 = ____
10) 23 + 45 = ____
11) 34 + 25 = ____
12) 42 + 31 = ____

Q6:-Solve the following sums with carrying:-

66	34	28	58	12
+25	+48	+47	+25	+28
☐	☐	☐	☐	☐
47	37	57	48	34
+49	+28	+48	+13	+47
☐	☐	☐	☐	☐
56	38	17	82	35
+27	+42	+54	+18	+25
☐	☐	☐	☐	☐

Q7:- Write and learn table of 3 and 4 on notebook.

Do Page No. 29 to 33 yourself on book.

HOLY FAITH PRESENTATION SCHOOL